steel quiz

This month's Steel Quiz takes a look at approximate second-order analysis as covered in Appendix 8 of the AISC *Specification* (**www.aisc.org/2010spec**).

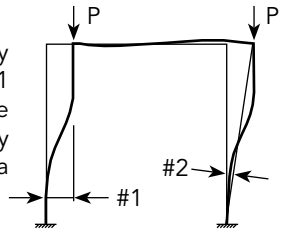

Figure 1

1 The displacement indicated by dimension #____ in Figure 1 results in a P-Δ effect and the displacement indicated by dimension #_____ results in a P-δ effect.

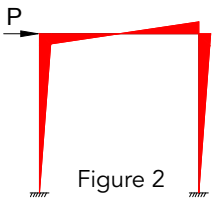

Figure 2

2 Equation (A-8-1) from the AISC *Specification* is shown below (Question 4). M_{nt} corresponds to the moments shown in Figure ___ and M_{lt} corresponds to the moments in Figure ____. (Choose between Figures 2 and 3.)

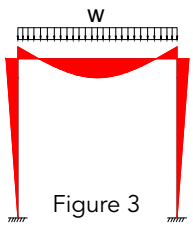

Figure 3

3 True or False: Gravity loads do not generate sidesway reaction forces.

4 In Equations (A-8-1) and (A-8-2) shown below, the B_1 multiplier account for _____ effects and the B_2 multiplier account for _____effects (choose between P-Δ and P-δ).

$$M_r = B_1 M_{nt} + B_2 M_{lt} \qquad \text{(A-8-1)}$$
$$P_r = P_{nt} + B_2 P_{lt} \qquad \text{(A-8-2)}$$

5 True or False: The B_1 multiplier should be taken as 1.0 for members that are not subject to compression.

6 True or False: When using the direct analysis method and calculating B_2, the first-order inter-story drift, Δ_H, in Equation (A-8-7) should be determined based on an analysis using reduced stiffness as covered in Section C2.3.

$$P_{e\ story} = R_M \frac{HL}{\Delta H} \qquad \text{(A-8-7)}$$

TURN PAGE FOR ANSWERS

steel quiz | ANSWERS

1. Dimension #1 results in a P-Δ effect and Dimension #2 results in a P-δ effect. P-Δ effects are the effects of loads acting on the displaced location of joints or nodes in a structure. P-δ effects are the effects of loads acting on the deflected shape of a member between joints or nodes.

2. Figure 3, Figure 2. The moments in Figure 3 correspond with M_{nt}, the first-order moment with the structure restrained against lateral translation. The moments in Figure 2 correspond with M_{lt}, the first-order moment due to lateral translation of the structure only. For structures where gravity load causes negligible lateral translation, P_{nt} and M_{nt} are the effects of gravity load and P_{lt} and M_{lt} are the effects of lateral load.

3. False. Sidesway can occur under gravity loads, and ignoring this in sensitive structures can lead to significant errors in the second-order moments. This is especially true for frames with unsymmetrical framing and/or loading.

4. P-δ , P-Δ. The B_1 multiplier is used to account for P-δ effects. The B_2 multiplier is used to account for P-Δ effects.

5. True. This is stated in Section 8.2 of the AISC *Specification*.

6. True. Section 8.2.2 in the AISC *Specification* states that the first-order inter-story drift, Δ_H, is "computed using the stiffness required to be used in the analysis (stiffness reduced as provided in Section C2.3 when the direct analysis method is used)."

Steel SolutionsCenter

Everyone is welcome to submit questions and answers for Steel Quiz. If you are interested in submitting one question or an entire quiz, contact AISC's Steel Solutions Center at 866.ASK.AISC or at **solutions@aisc.org**.